ADDIZIONI CON LA NEVE

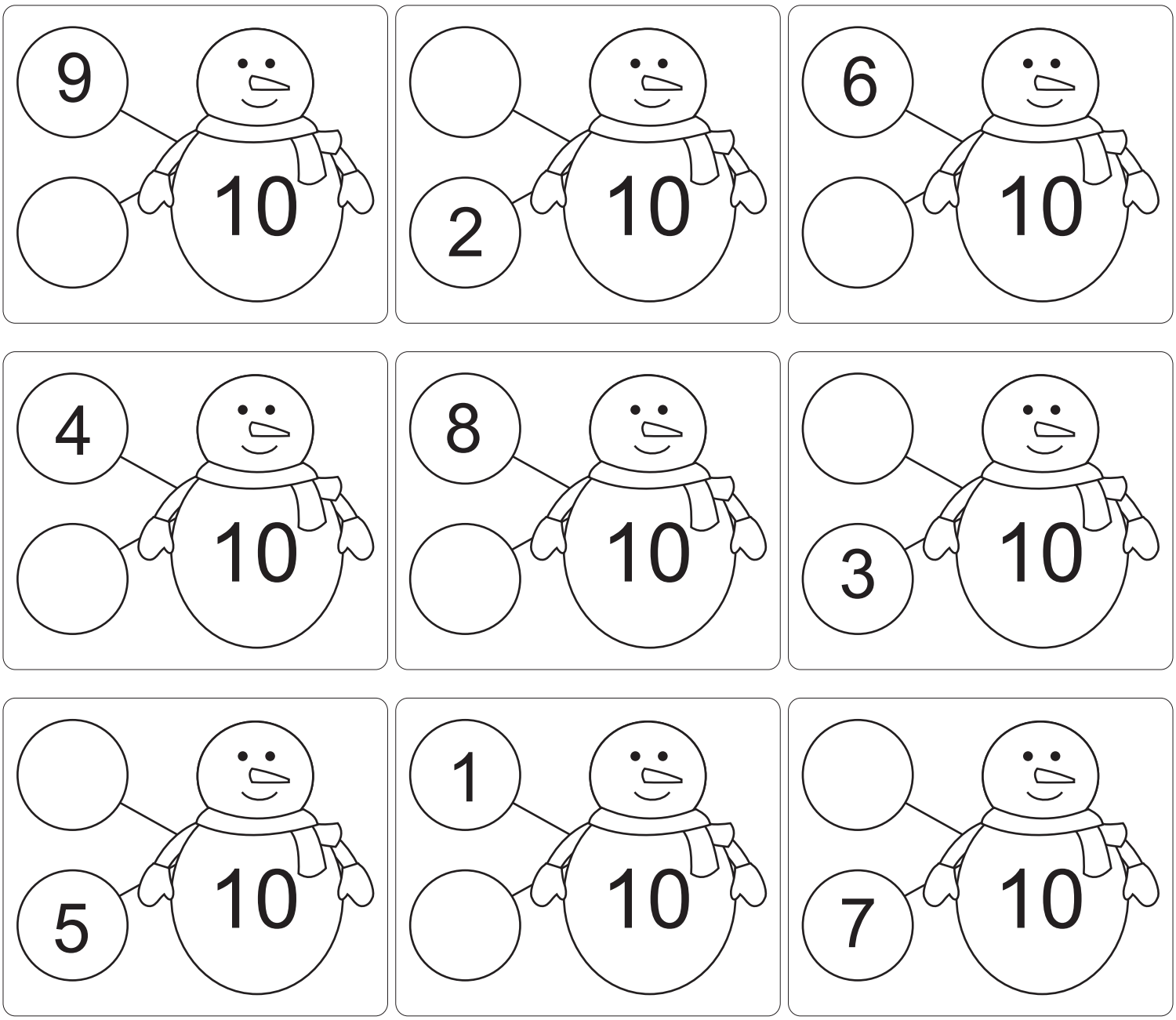

Quali saranno i numeri amici del 10?

Inserisci nelle palle di neve il numero che unito a quello dell'altra palla formerà il 10.

Disegna nel cerchio vuoto i fiocchi di neve mancanti.
Devi formare il numero 10.

Maestra Mary
www.maestramaryallervista.org

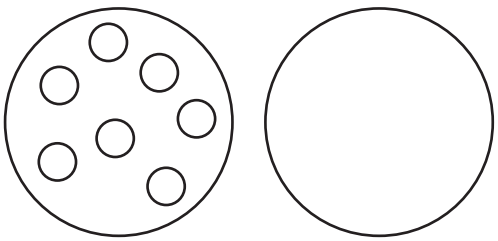

_____ + _____ = 10

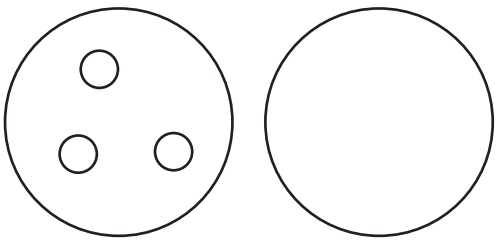

_____ + _____ = 10